Telling time - quarter hours

Grade 2 Time Worksheet

Write the time below each clock.

1. 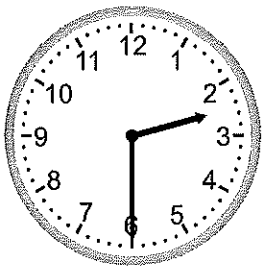

2. 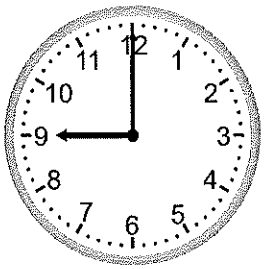

3. 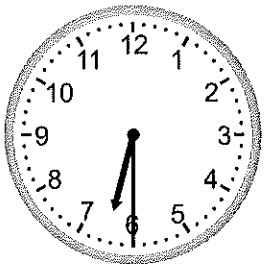

4. 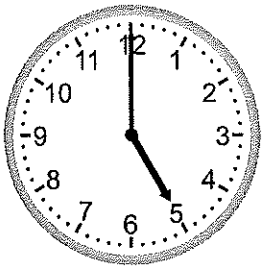

5. 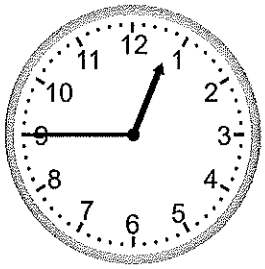

6. 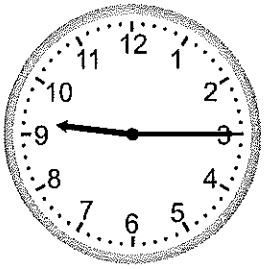

7. 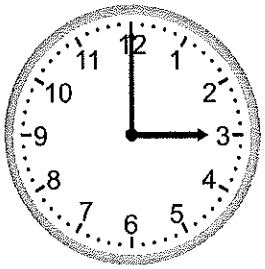

8. 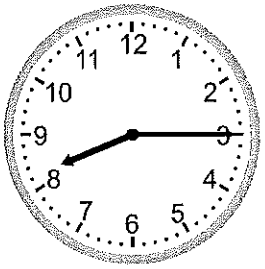

9. 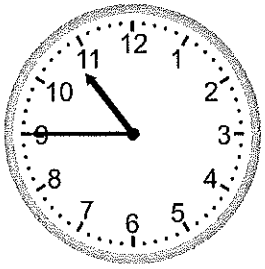

© www.k5learning.com

Telling time - quarter hours

Grade 2 Time Worksheet

Write the time below each clock.

1.

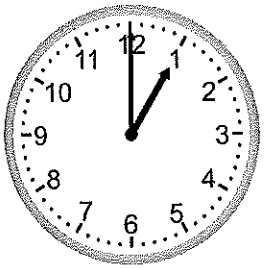

2.

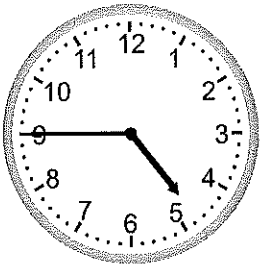

3.

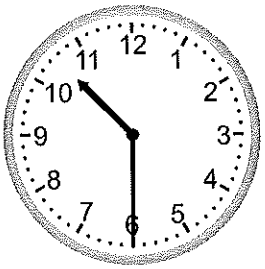

4.

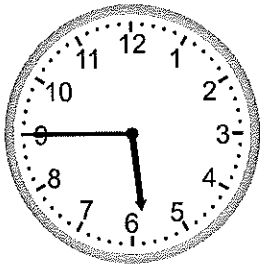

5.

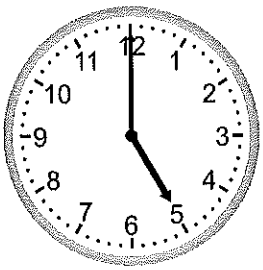

6.

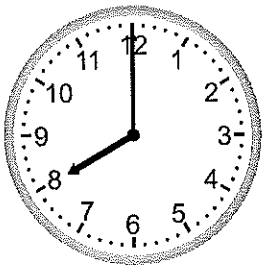

7.

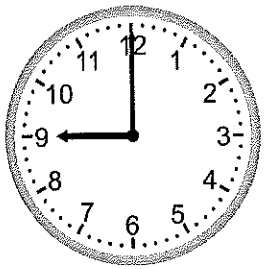

8.

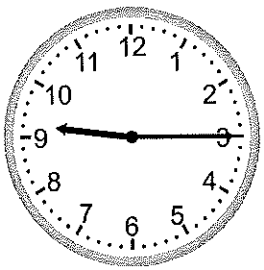

9.

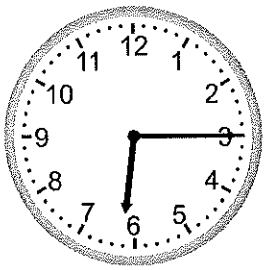

© www.k5learning.com

Telling time - quarter hours

Grade 2 Time Worksheet

Write the time below each clock.

1.
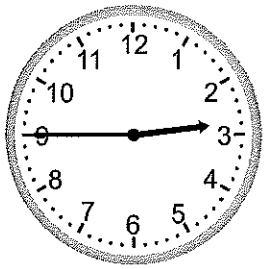

2.
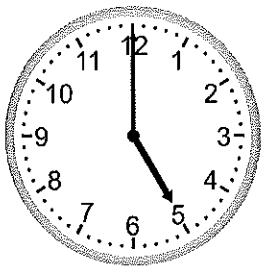

3.
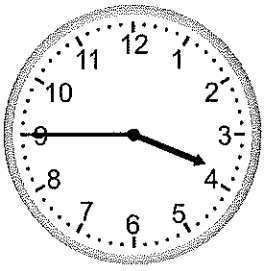

4.
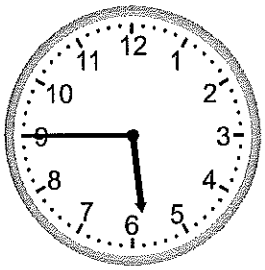

5.
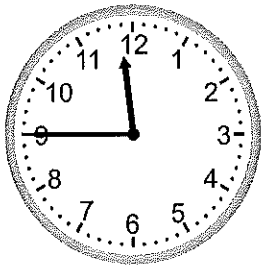

6.
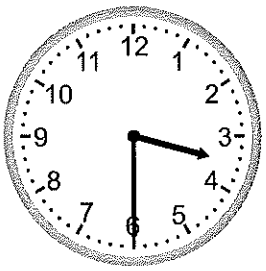

7.
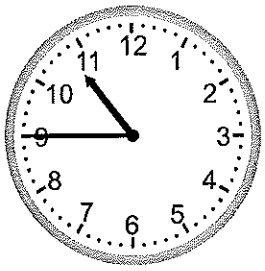

8.
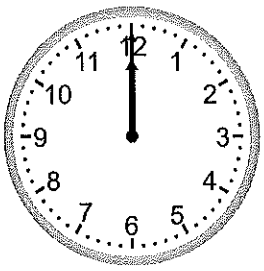

9.
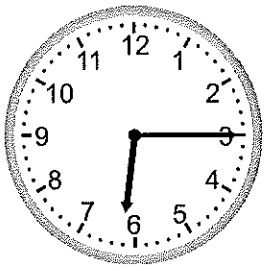

© www.k5learning.com

Telling time - quarter hours

Grade 2 Time Worksheet

Write the time below each clock.

1.
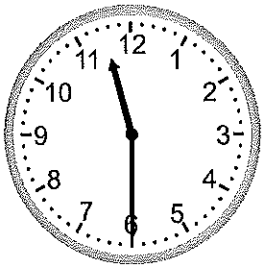

2.
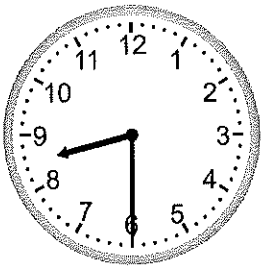

3.
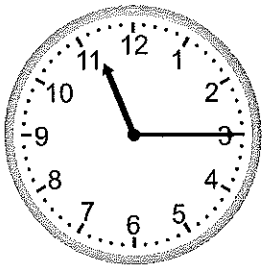

4.
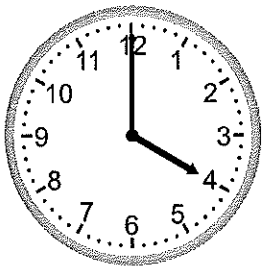

5.
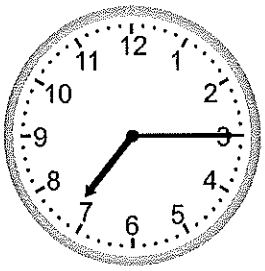

6.
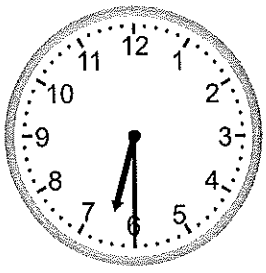

7.
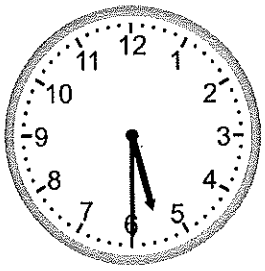

8.
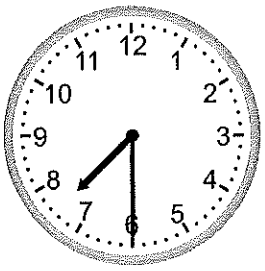

9.
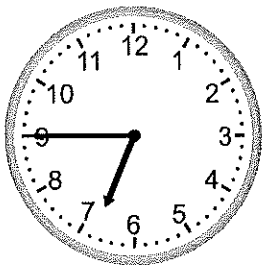

© www.k5learning.com

Telling time - quarter hours

Grade 2 Time Worksheet

Write the time below each clock.

1.
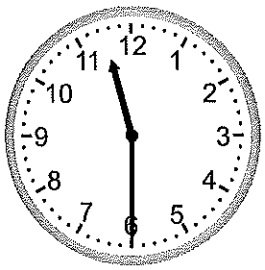

2.
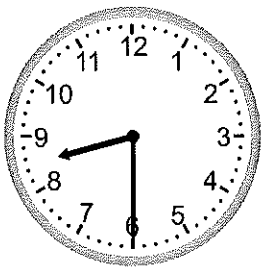

3.
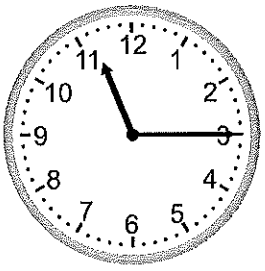

4.
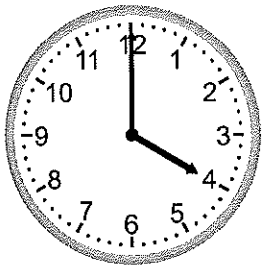

5.
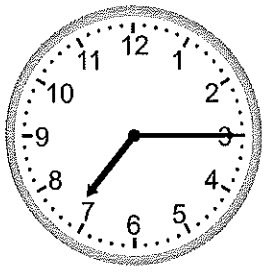

6.
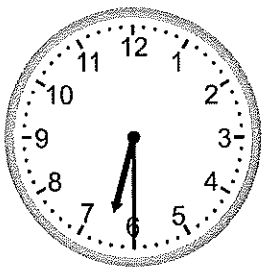

7.
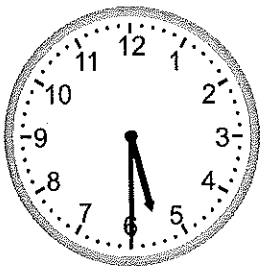

8.
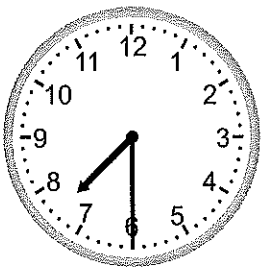

9.
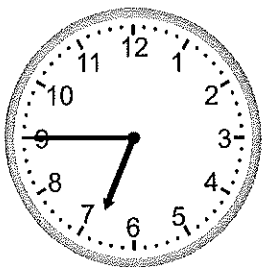

© www.k5learning.com